[illegible] éléments [illegible]ussi, [illegible] ue mise en œuvre ainsi que la [illegible] ver aux résultats souhaités. Il est divisé en un certain nombre de sections, en fonction de chaque métier ou de chacune des spécialités de la construction.

Exercice 3

1. Que représentent les symboles suivants (figure 30)?

Figure 30

a) F F	
b)	
c)	
d)	
e)	
f)	
g)	
h)	
i)	